Pearson Edexcel Level 3 GCE

Geography

Advanced
Paper 1

Sample assessment material for first teaching
September 2016
Resource Booklet

Paper Reference
9GE0/01

Do not return this Resource Booklet with the question paper.

Turn over

S49794A

©2016 Pearson Education Ltd.

PEARSON

SECTION A

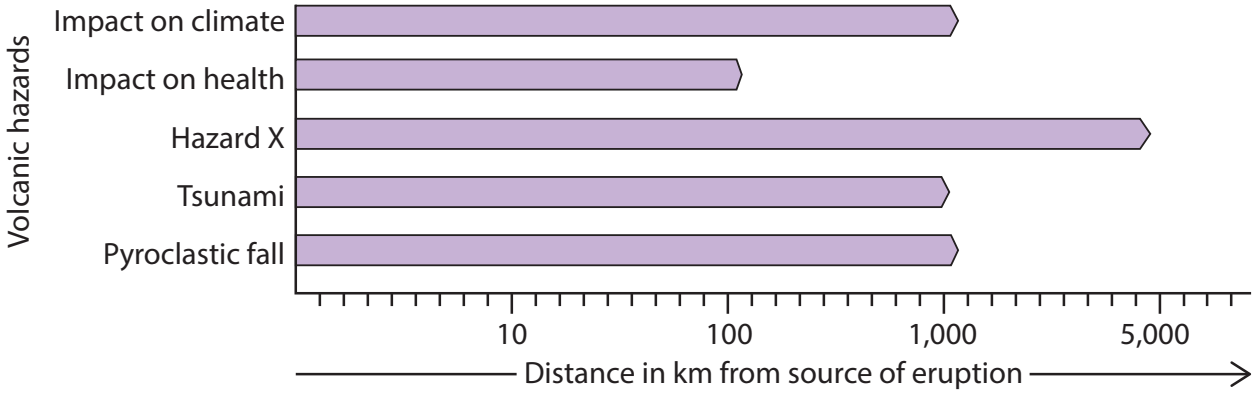

Figure 1

A graph showing the areal extent of selected volcanic hazards

The following resource relates to Question 1.

SECTION B

The following resource relates to Question 2.

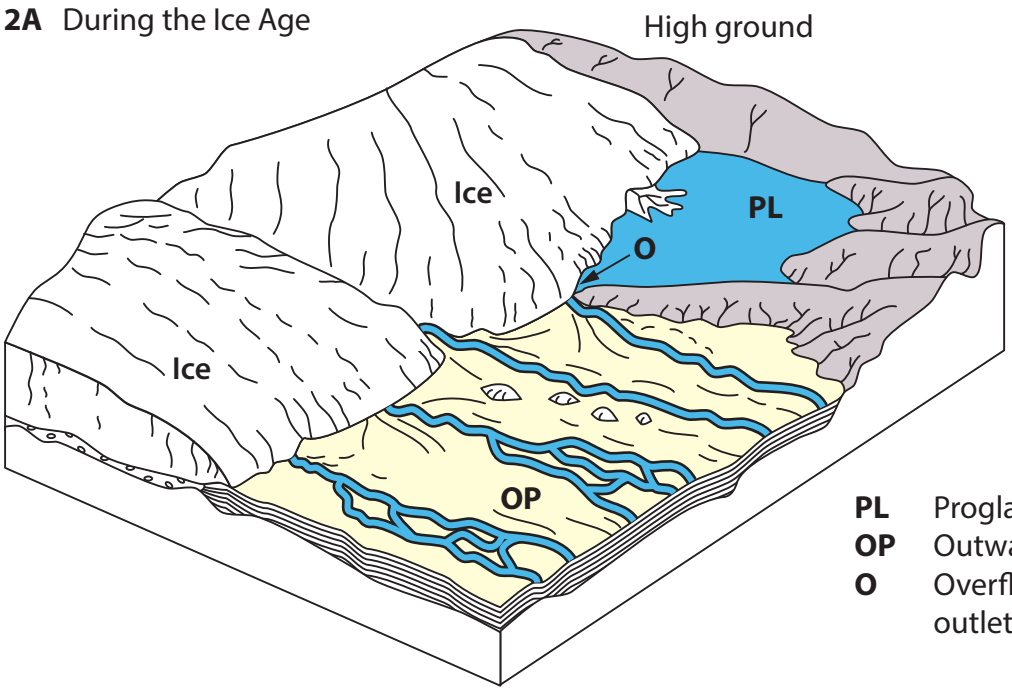

2A During the Ice Age

PL Proglacial lake
OP Outwash plain (sandur)
O Overflow from lake outlet of melt water

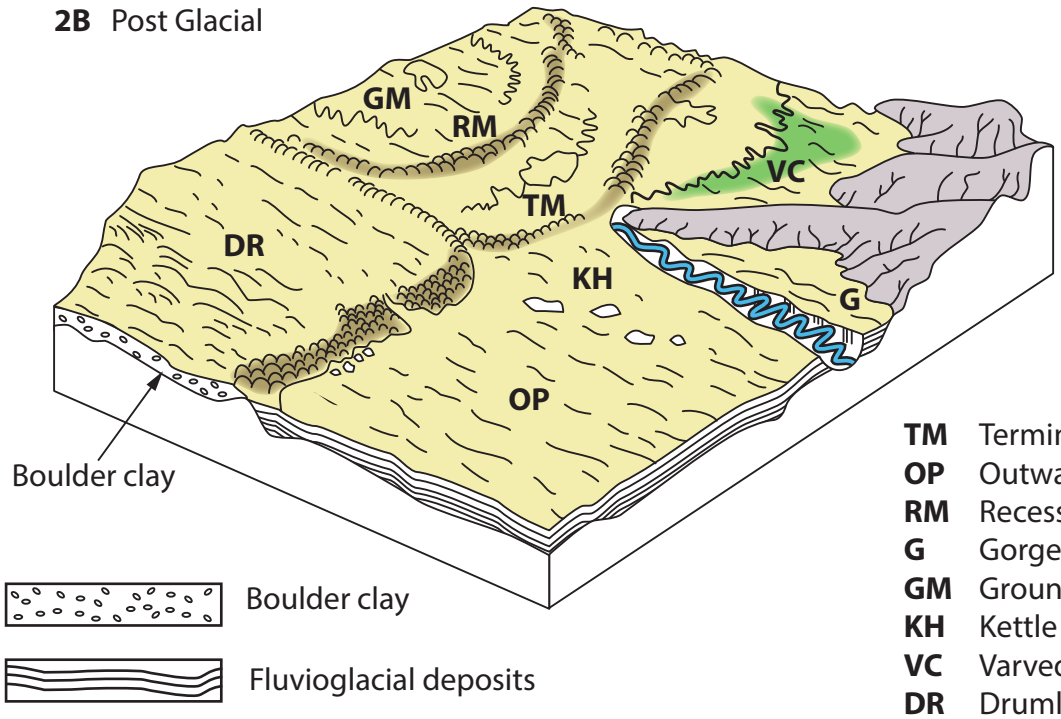

2B Post Glacial

TM Terminal moraine
OP Outwash plain (sandur)
RM Recessional moraine
G Gorge
GM Ground moraine
KH Kettle hole
VC Varved clay
DR Drumlins

(Source: http://kailadodge.tripod.com/id11.htm)

Figure 2

Two diagrams of a glaciated lowland during and after the Ice Age

The following resource relates to Question 3.

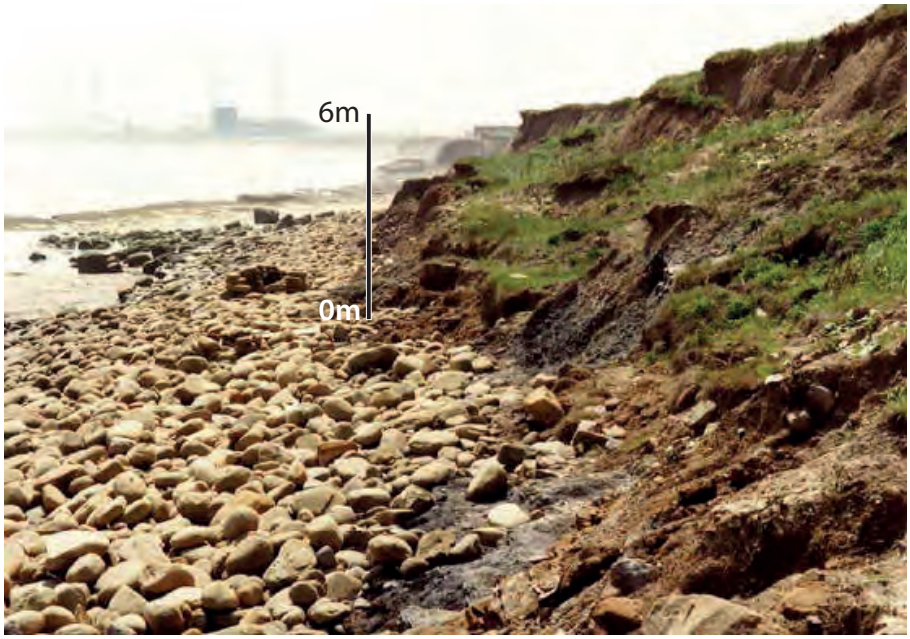

Photograph 3A

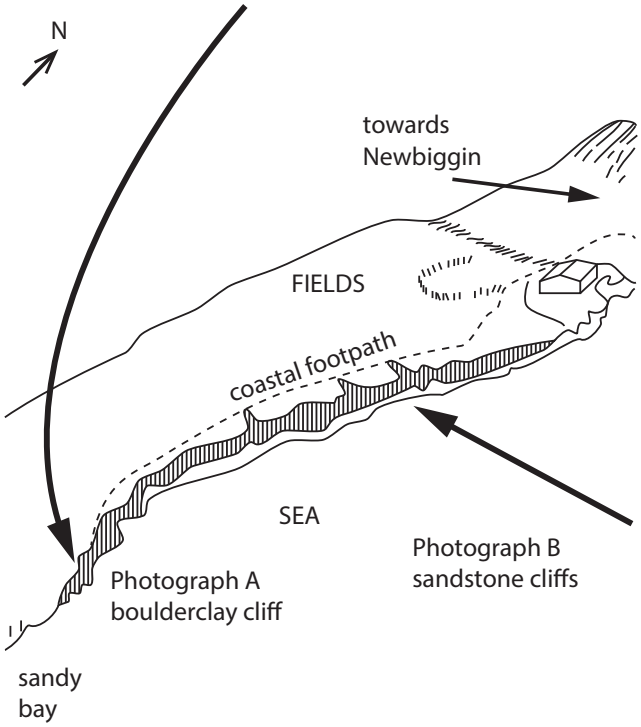

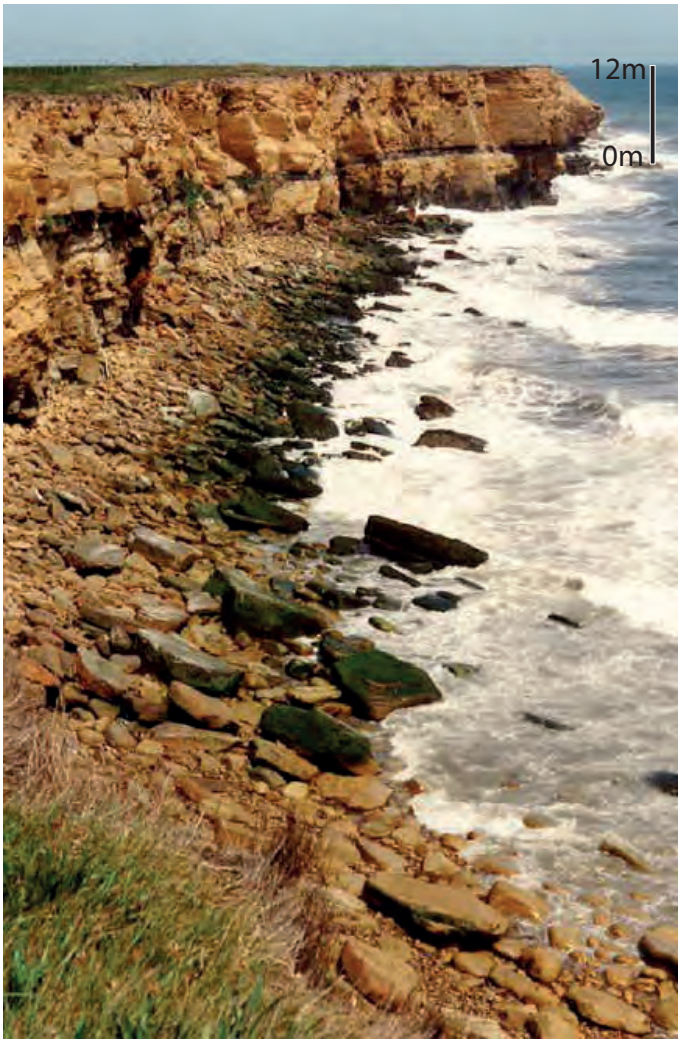

Photograph 3B

(Source: Photos – Sue Warn)

Figure 3

Two photos and a diagram showing contrasting coastal features in the north of England

SECTION C

The following resource relates to Question 4.

Area A

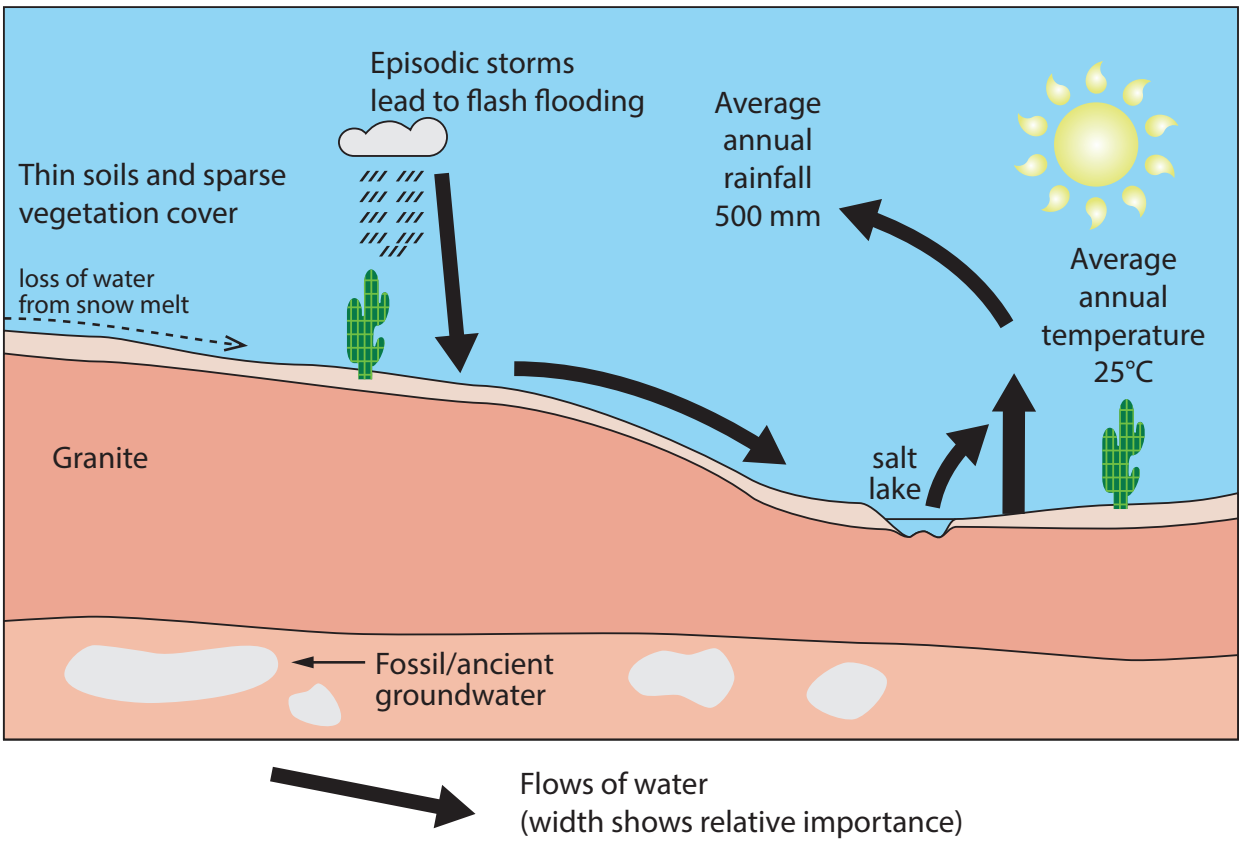

Figure 4A

Diagram showing the water cycles

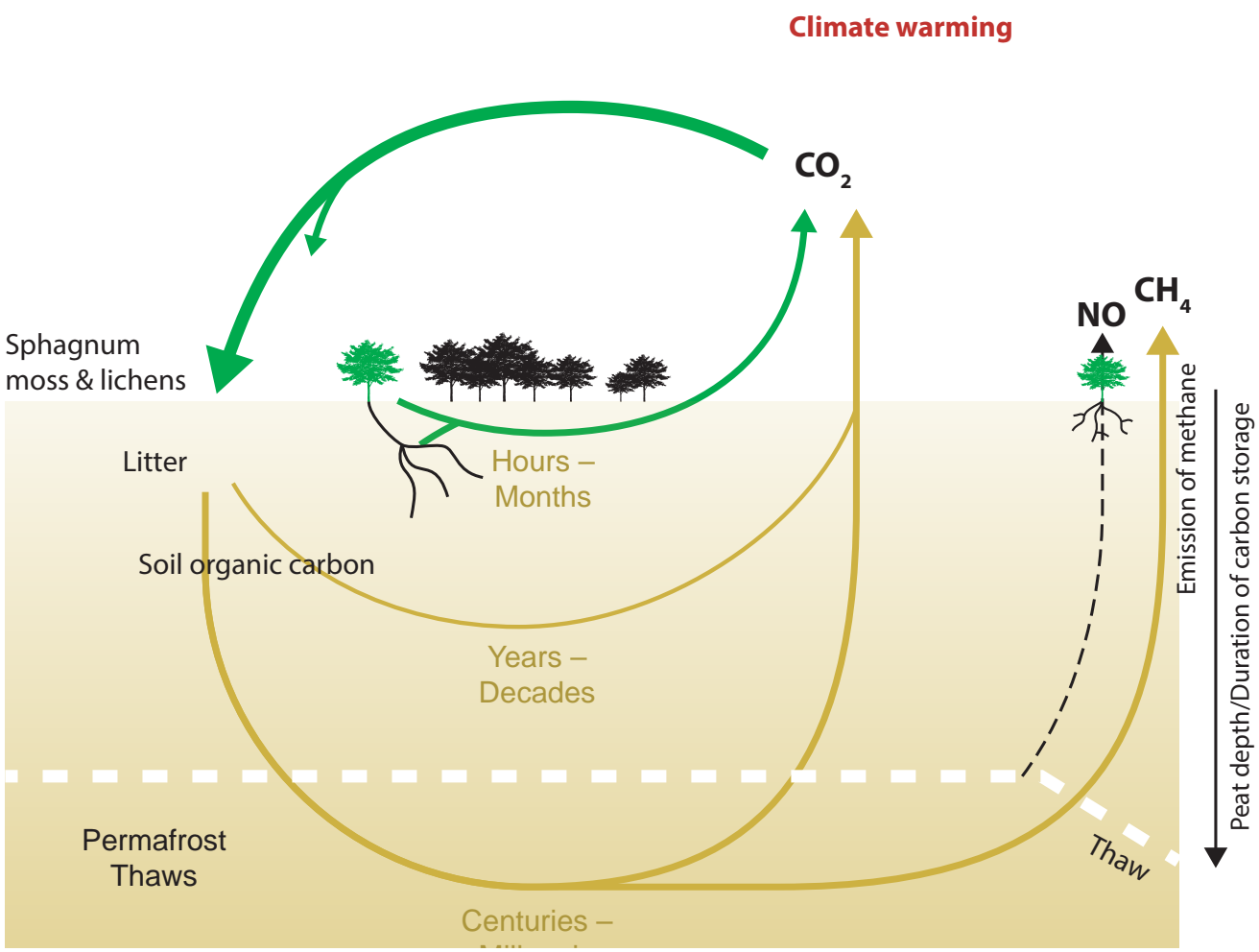

Figure 4B

Diagram showing how climate warming impacts onthe carbon cycle in a tundra environment

Every effort has been made to contact copyright holders to obtain their permission for the use of copyright material. Pearson Education Ltd. will, if notified, be happy to rectify any errors or omissions and include any such rectifications in future editions.